UNIVERSITY OF CAMBRIDGE INTERNATIONAL EXAMINATIONS
International General Certificate of Secondary Education

**GEOGRAPHY** **0460/42**

Paper 4 Alternative to Coursework **October/November 2010**

INSERT

**1 hour 30 minutes**

**READ THESE INSTRUCTIONS FIRST**

This Insert contains Figs 1 and 2 for Question 1, Figs 5 and 6 and Photographs A, B, C, D and E for Question 2.

This document consists of **7** printed pages and **1** blank page.

DC (LEO/SW) 23698/6
© UCLES 2010

UNIVERSITY of CAMBRIDGE
International Examinations

**Fig. 1 for Question 1**

**Characteristics of a textbook example of a river**

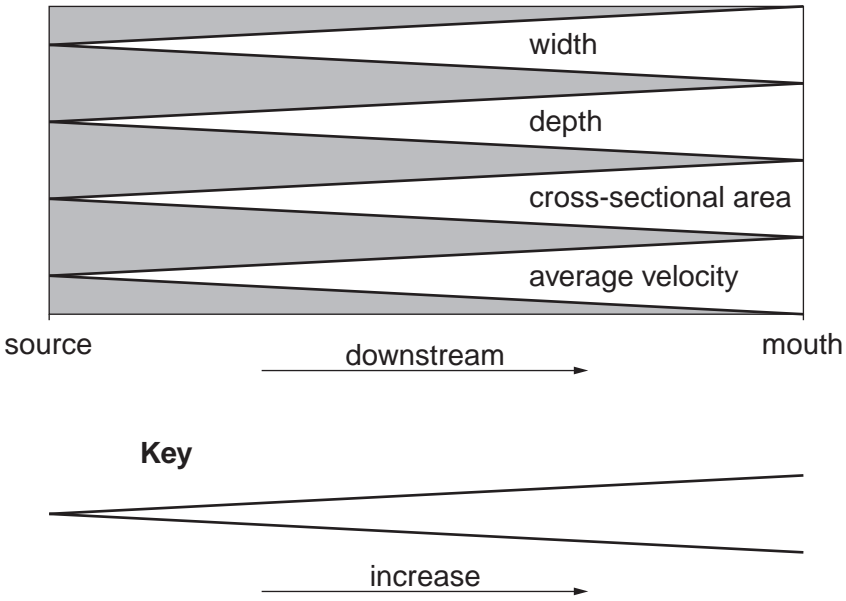


**Fig. 2 for Question 1**

**Cross-section at Site 1**

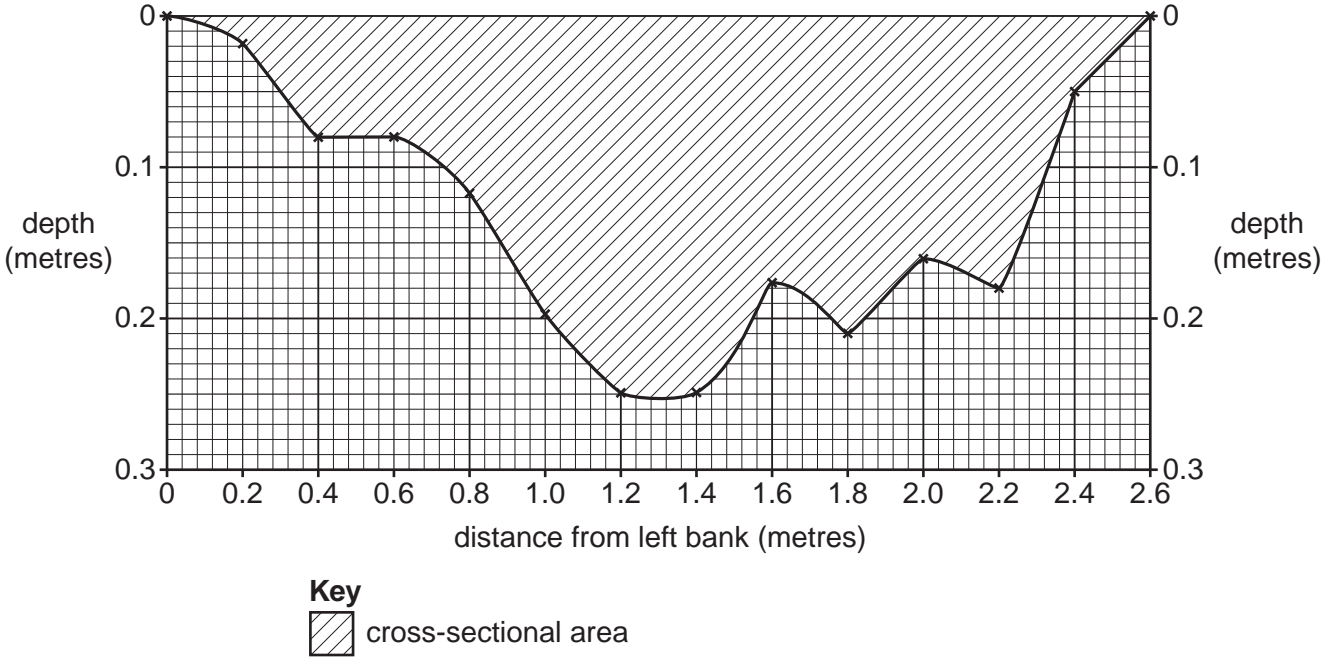

**Fig. 5 for Question 2**

**Factors affecting the location of high-technology industries**

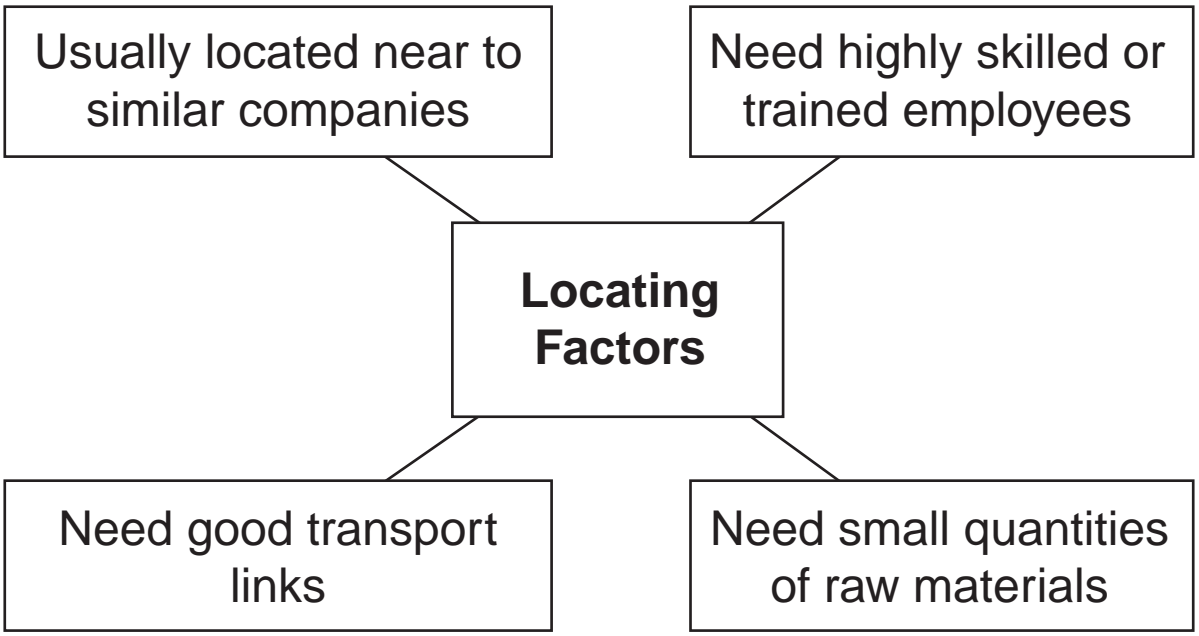

**Fig. 6 for Question 2**

**Industrial Estate**

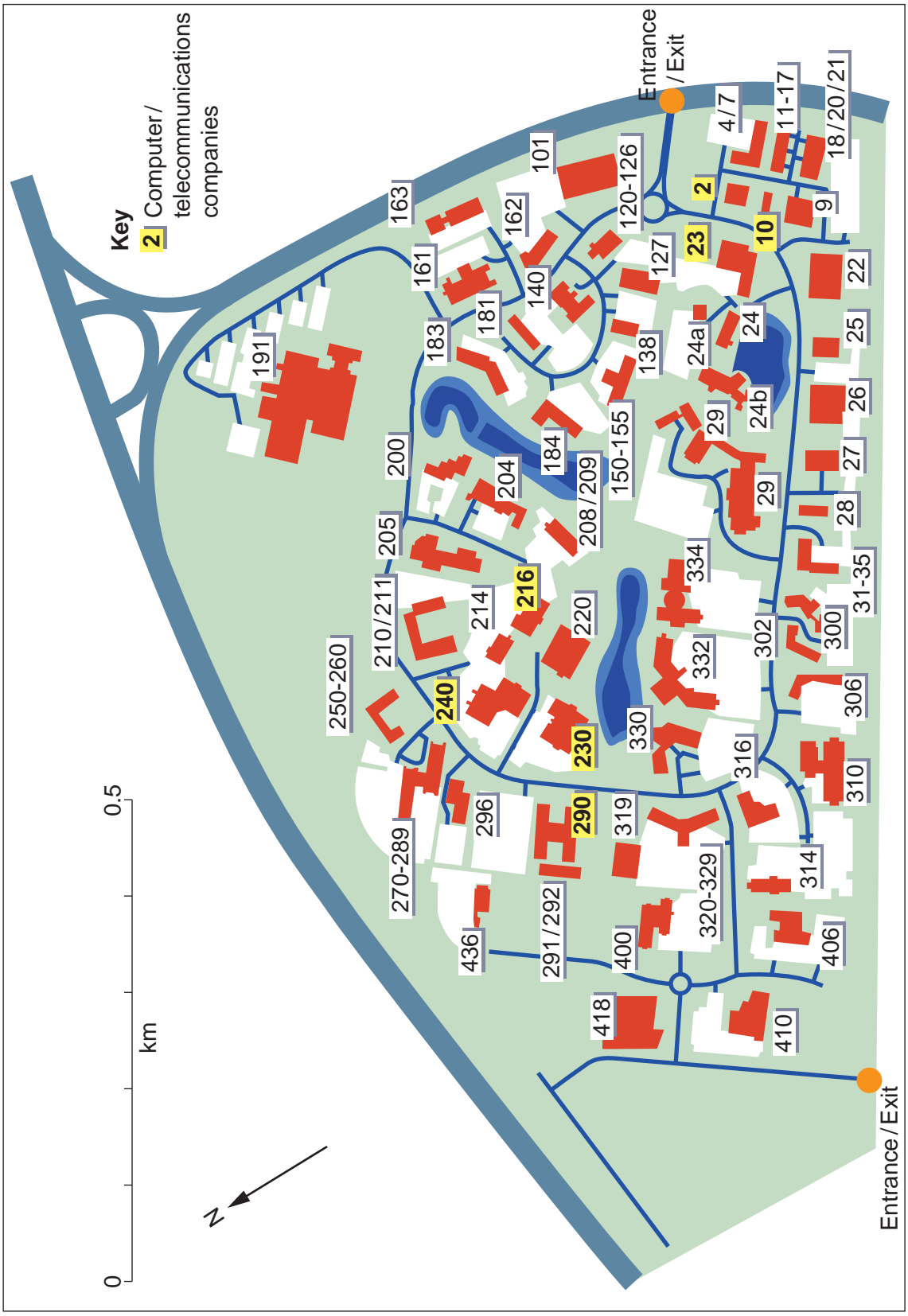

Photograph A for Question 2

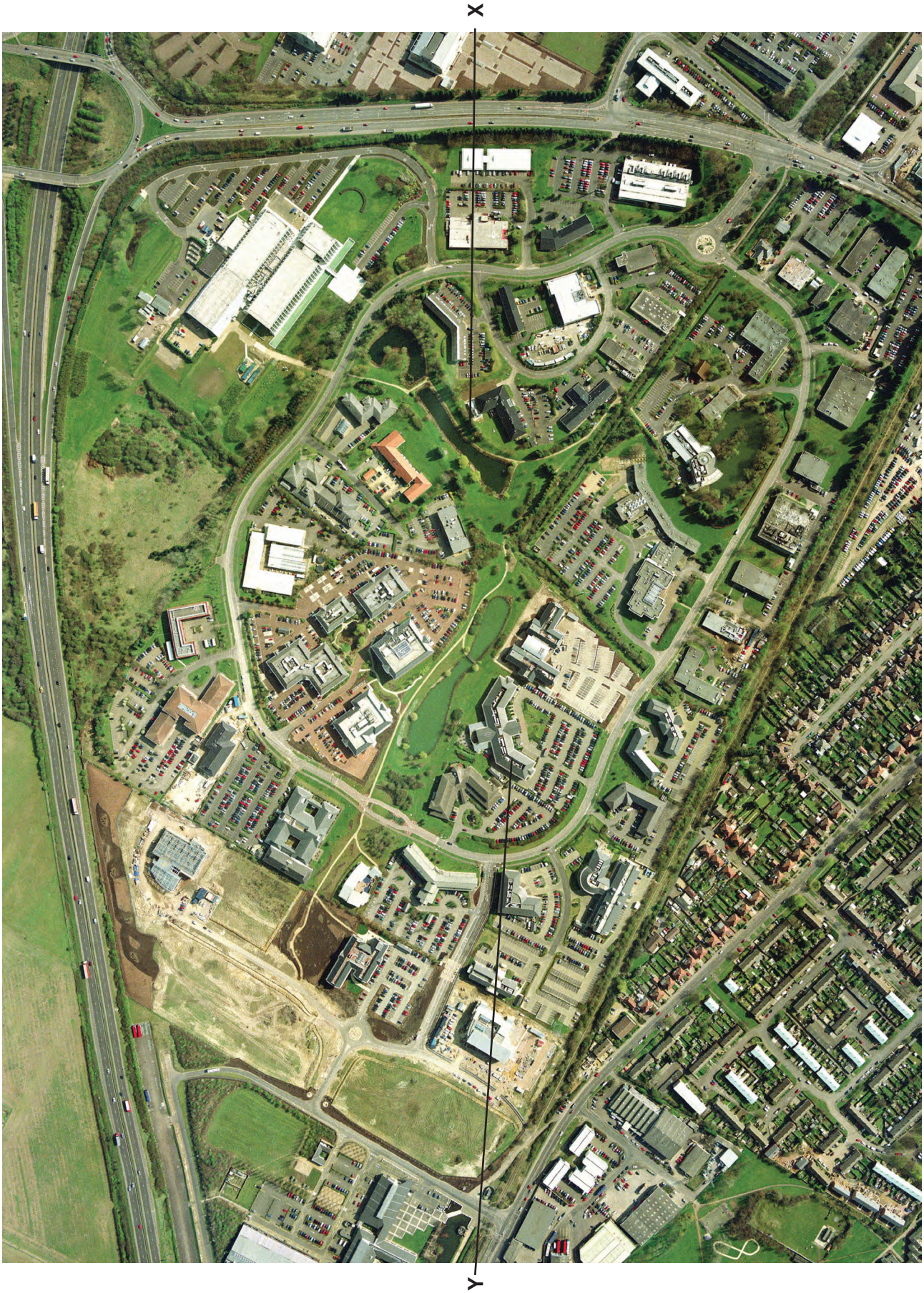

**Photograph B for Question 2**

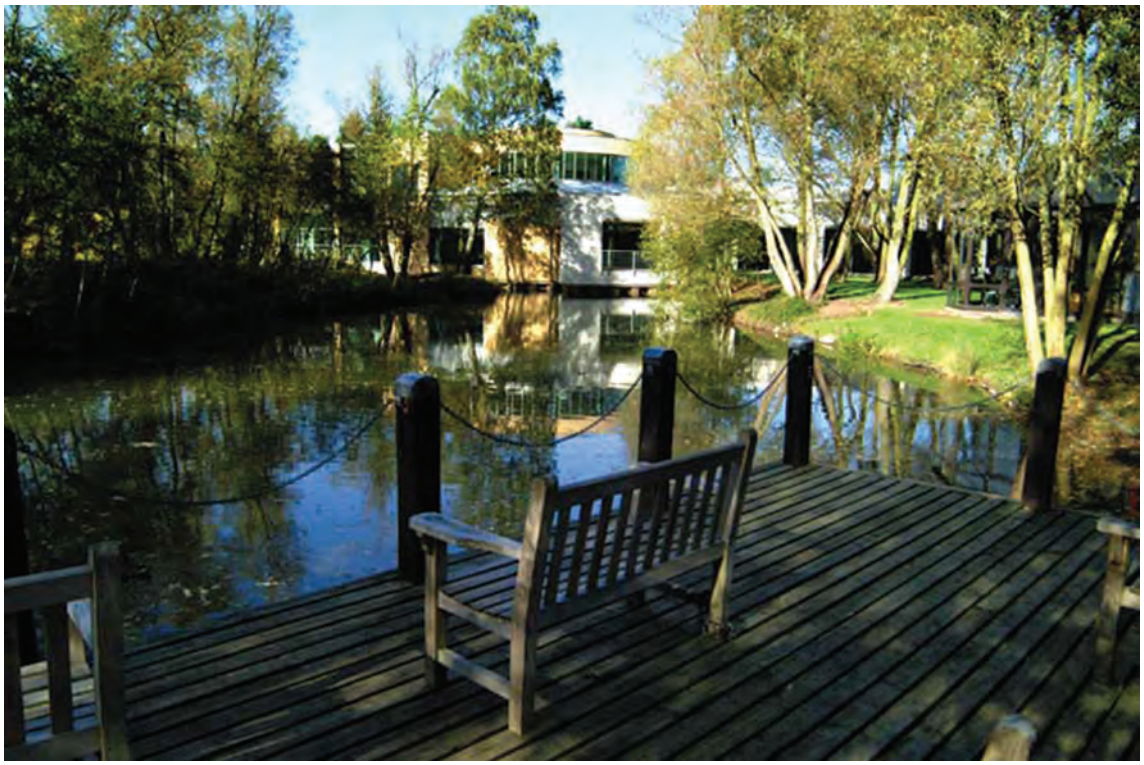

**Photograph C for Question 2**

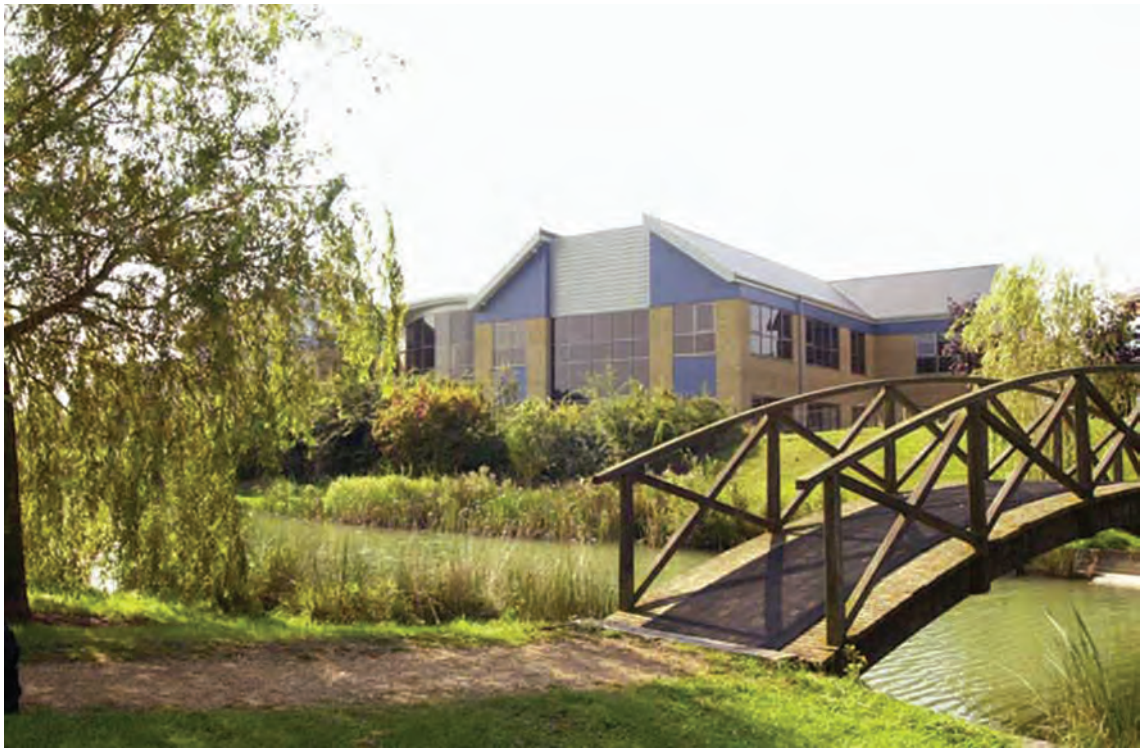

© UCLES 2010

**Photograph D for Question 2**

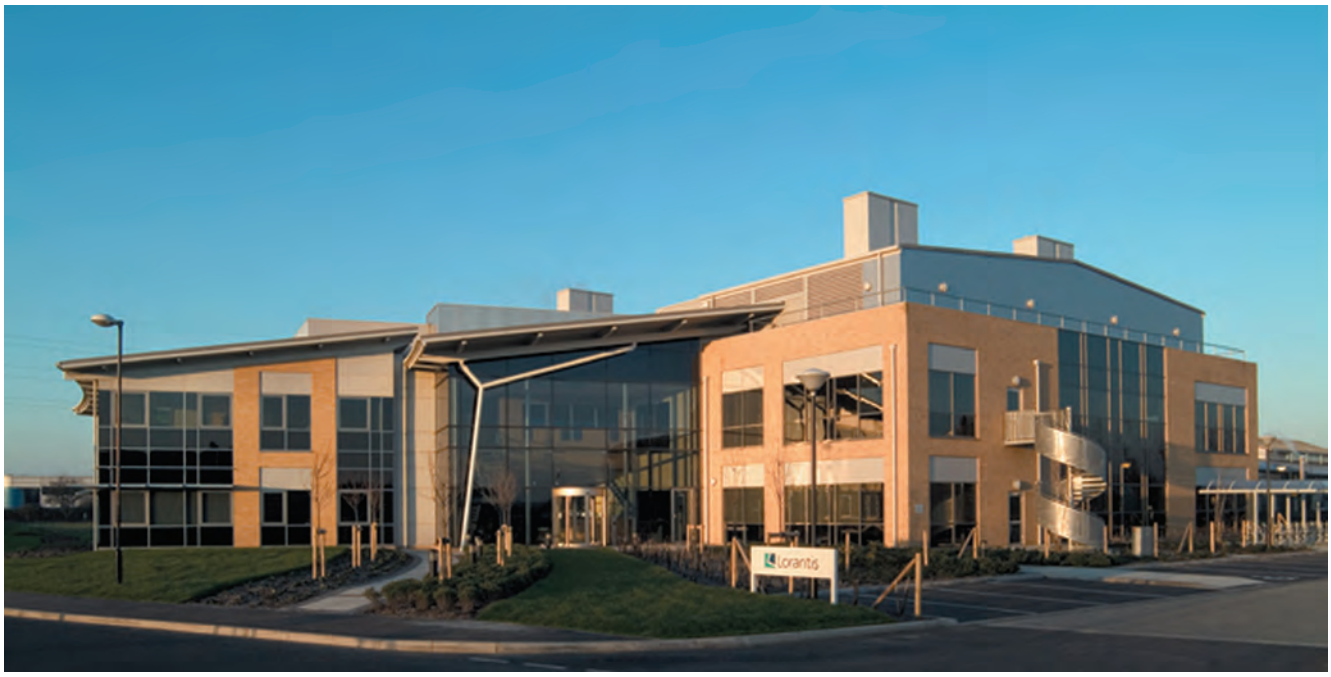


**Photograph E for Question 2**

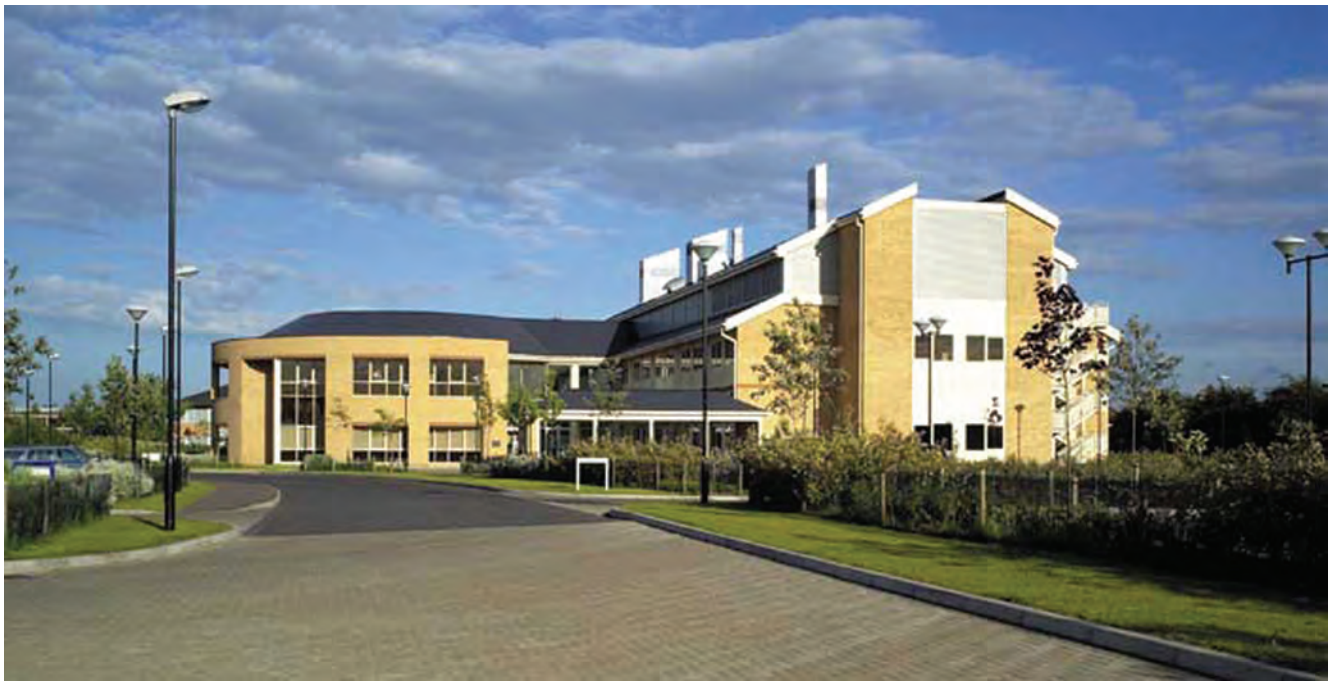

**BLANK PAGE**

University of Cambridge International Examinations is part of the Cambridge Assessment Group. Cambridge Assessment is the brand name of University of Cambridge Local Examinations Syndicate (UCLES), which is itself a department of the University of Cambridge.

© UCLES 2010